TRIGONOMETRY

1 Find, in radians to 2 decimal places, the values of θ in the interval $0 \leq \theta \leq 2\pi$ for which

a $\sin(\theta + \frac{\pi}{4}) = 0.4$, **(3)**

b $1 - 3\cos 2\theta = 0$. **(5)**

2 **a** Sketch the curve $y = \sin 3x$ for x in the interval $0 \leq x \leq 180°$, showing the coordinates of the turning points of the curve. **(3)**

b Solve, for θ in the interval $0 \leq \theta \leq 360°$, the equation

$$\tan^2\theta - 2\tan\theta - 3 = 0.$$ **(6)**

3

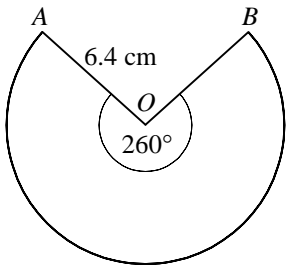

The diagram shows the major sector OAB of a circle, centre O, radius 6.4 cm.
The reflex angle subtended by the major arc AB at O is 260°.

a Express 260° in radians, correct to 3 decimal places. **(1)**

b Find the perimeter of the major sector OAB. **(3)**

c Find the area of the major sector OAB. **(2)**

4 Solve, for θ in the interval $0 \leq \theta \leq 360°$, the equation

$$3\cos^2\theta + 6\cos\theta = 2\sin^2\theta + 6,$$

giving your answers to 1 decimal place. **(7)**

5

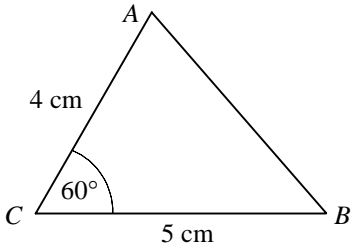

The diagram shows triangle ABC in which $AC = 4$ cm, $BC = 5$ cm and $\angle ACB = 60°$.

a Find the exact area of triangle ABC. **(2)**

b Show that $AB = \sqrt{21}$ cm. **(3)**

c Find the value of $\sin(\angle ABC)$ in the form $k\sqrt{7}$ where k is an exact fraction. **(3)**

6 Find, to 1 decimal place, the values of x in the interval $0 \leq x \leq 360$ for which

$$\tan(2x + 15)° = 2.$$ **(6)**

7 Find the values of θ in the interval $0 \leq \theta \leq 360°$ for which

$$\sin\theta\tan\theta - \cos\theta = 1.$$ **(8)**

© Solomon Press

8 The line with equation $y = 6$ intersects the circle with equation $x^2 + y^2 - 10x - 2y - 3 = 0$ at the points P and Q.

a Find the coordinates of the centre and the radius of the circle. **(3)**

b Find the coordinates of the points P and Q. **(3)**

c Find the area of the minor segment enclosed by the chord PQ and the circle. **(6)**

9 Find the values of θ in the interval $0 \le \theta \le 360°$ for which

$$5\sin^2\theta + 5\sin\theta + 2\cos^2\theta = 0.$$ **(8)**

10

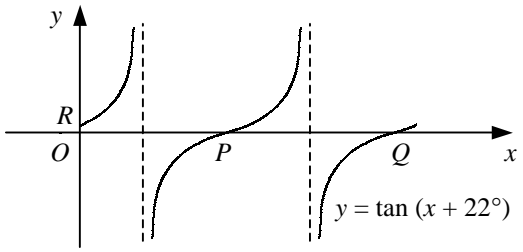

The diagram shows the curve $y = \tan(x + 22°)$ for x in the interval $0 \le x \le 360°$.

a Write down the coordinates of the points P and Q where the curve crosses the x-axis. **(2)**

b Find the coordinates of the point R where the curve meets the y-axis. **(1)**

c Write down the equations of the curve's asymptotes. **(2)**

11 **a** Find, to 1 decimal place, the values of x in the interval $0 \le x \le 360°$, for which

$$5\sin x = 2\cos x.$$ **(4)**

b Solve, for y in the interval $0 \le y \le 2\pi$, the equation

$$2\sin^2 y - \sin y = 1,$$

giving your answers in terms of π. **(6)**

12 Solve, for θ in the interval $-180° \le \theta \le 180°$, the equation

$$3\cos^2\theta - 5\cos\theta + 2\sin^2\theta = 0,$$

giving your answers to 1 decimal place. **(7)**

13

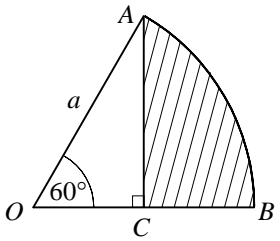

The diagram shows the circular sector OAB, centre O. The point C lies on OB such that AC is perpendicular to OB.

Given that $OA = a$, and that $\angle AOB = 60°$,

a find the area of sector OAB in terms of a and π, **(3)**

b find the length OC in terms of a, **(1)**

c show that the area of the shaded region bounded by the arc AB and the straight lines AC and BC is given by $\frac{1}{24}a^2(4\pi - 3\sqrt{3})$. **(5)**

© Solomon Press